Name _____ Date _____

Grade Level: 1st Grade | Standard: 1.N.1, 1.D.1

How Do You Like to Move?

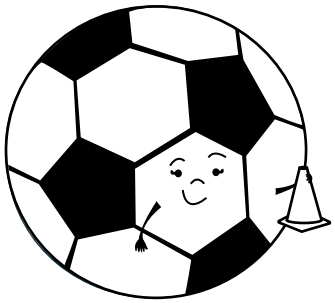

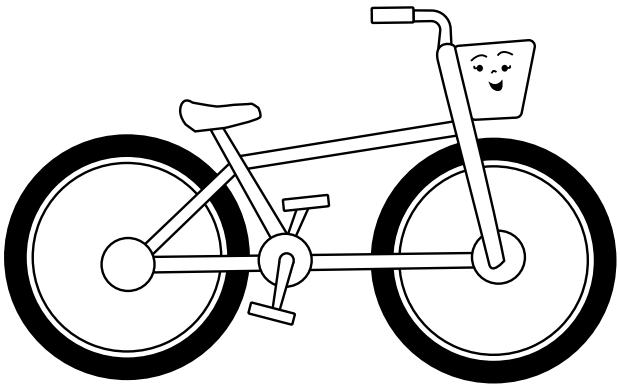

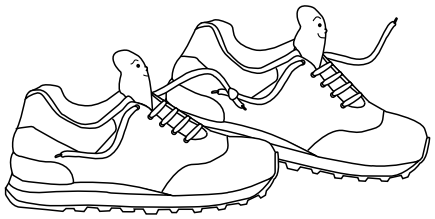

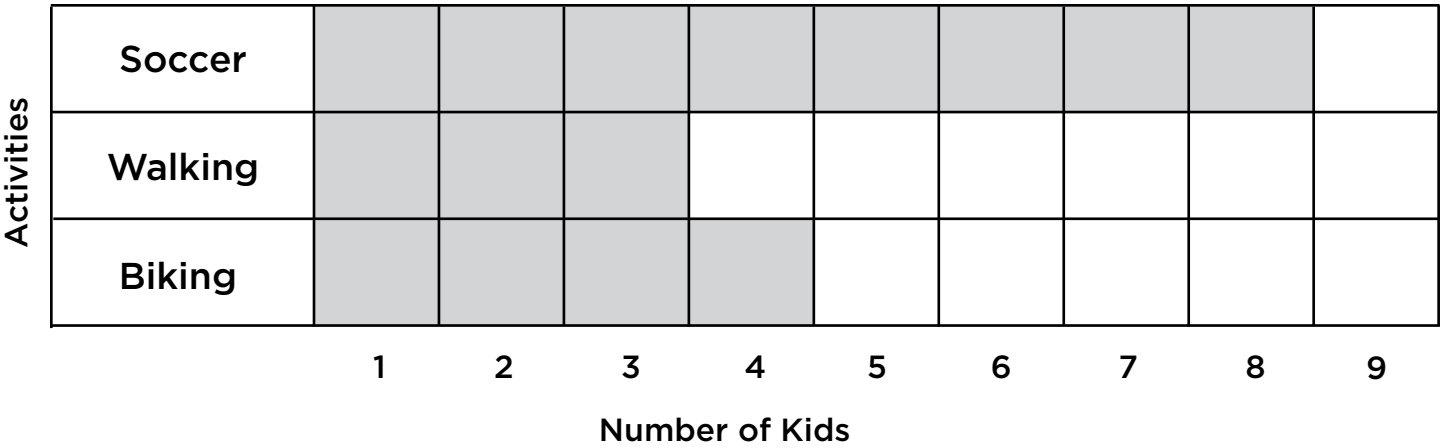

Directions: Physical activity boosts our energy! Use this bar graph to answer each question below.

1. How many kids play soccer? _____

2. How many kids walk? _____

3. How many more kids play soccer than bike? _____

4. How many kids play soccer and walk combined? _____

5. Which activity do the most kids perform? _____

6. Which activity do the least kids perform? _____

ANSWER KEY

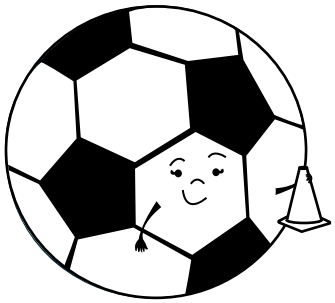

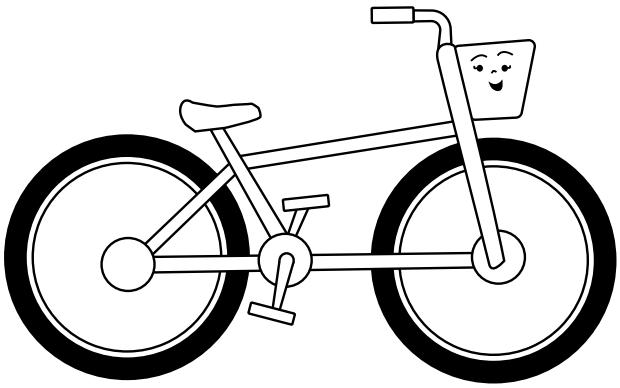

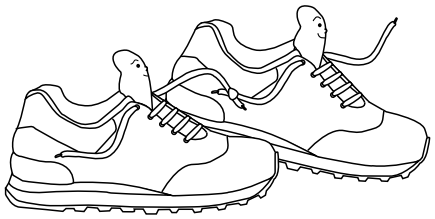

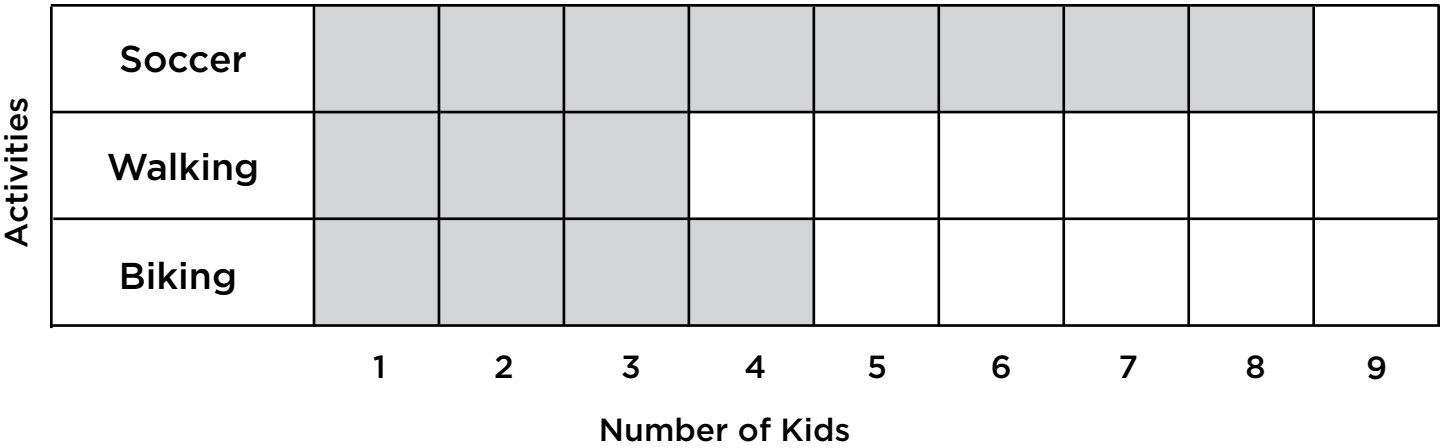

Directions: Physical activity boosts our energy! Use this bar graph to answer each question below.

1. How many kids play soccer? 8

2. How many kids walk? 3

3. How many more kids play soccer than bike? 4

4. How many kids play soccer and walk combined? 11

5. Which activity do the most kids perform? soccer

6. Which activity do the least kids perform? walking