Name _____ Date _____

Grade Level: 1st Grade | Standard: 1.N.2.1

Meal Time Math

Directions: Count each item and write the answers next to the plus (+) and minus (-) signs. Then, calculate the total number of items.

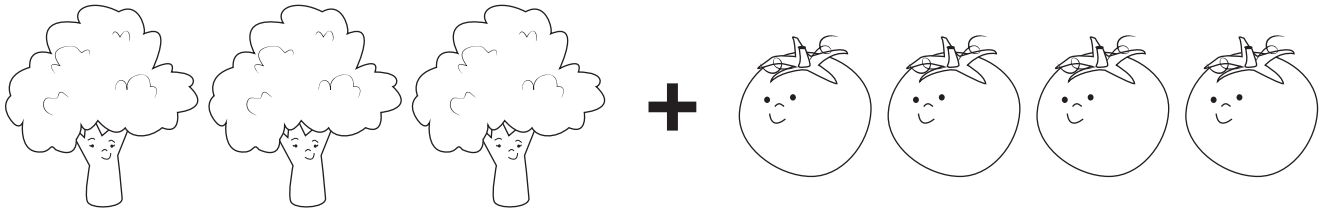

_____ + _____ = _____

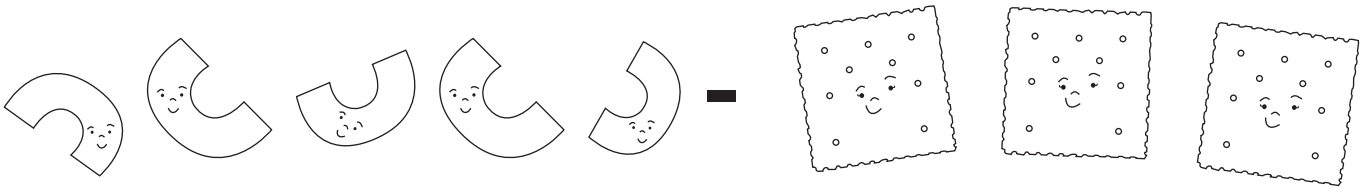

_____ - _____ = _____

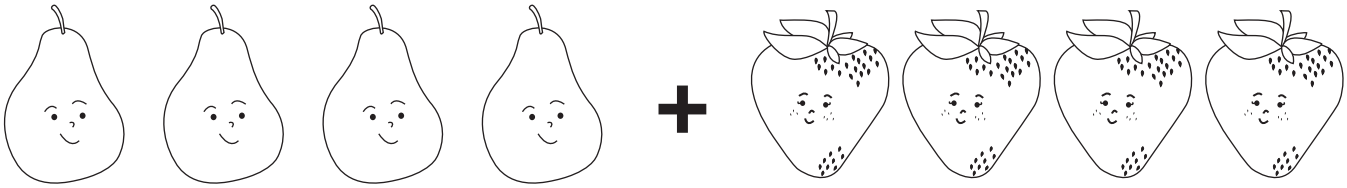

_____ + _____ = _____

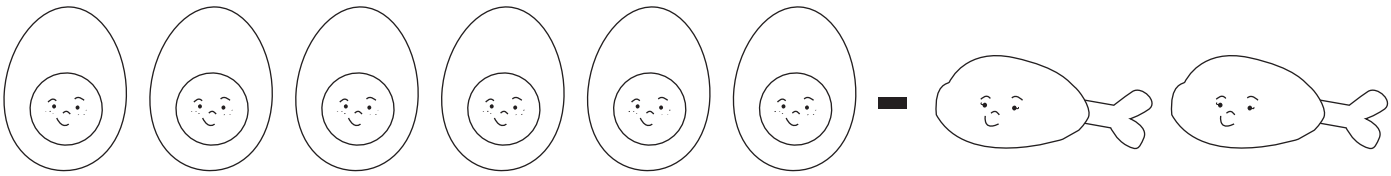

_____ - _____ = _____

Name _____ Date _____

Grade Level: 1st Grade | Standard: 1.N.2.1

ANSWER KEY

Directions: Count each item and write the answers next to the plus (+) and minus (-) signs. Then, calculate the total number of items.

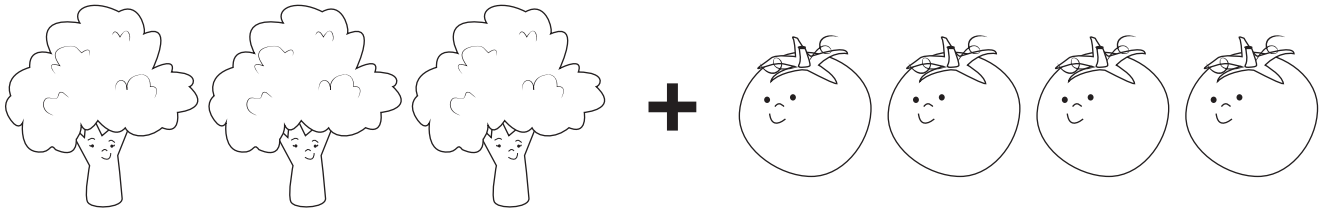

3 + 4 = 7

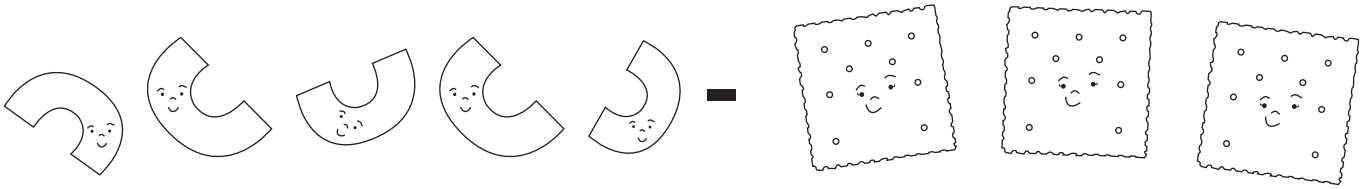

5 - 3 = 2

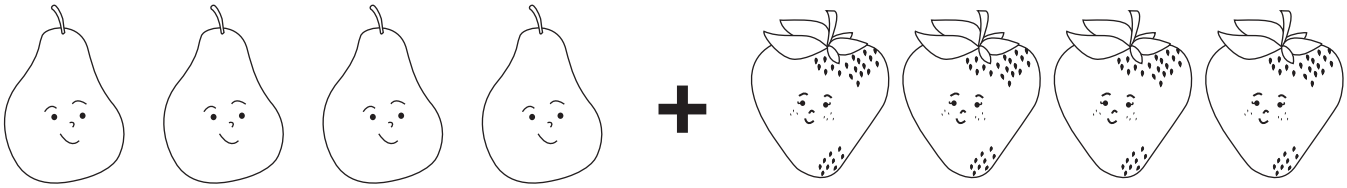

4 + 4 = 8

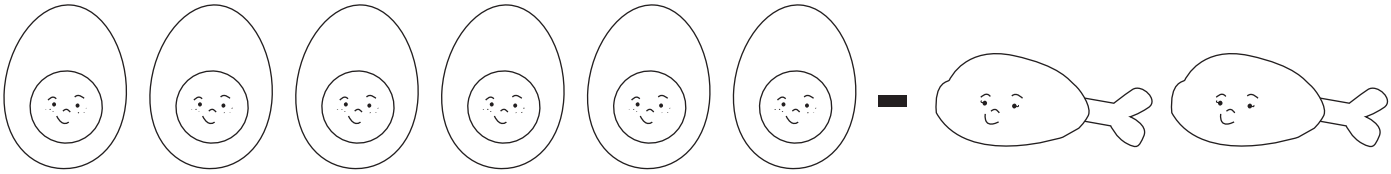

6 - 2 = 4